Numeracy_Counting

Count the number of items in each box and circle the answer.

6 2 4	7 9 5
3 5 7	8 5 4
1 2 4	9 7 8
6 7 8	8 10 5
3 2 1	7 9 4

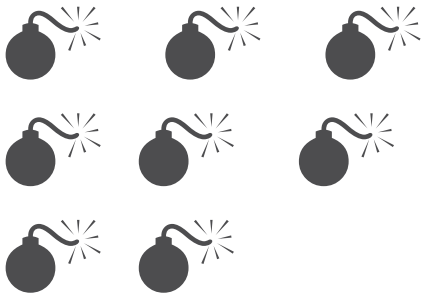

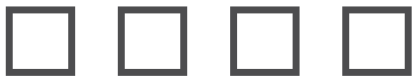

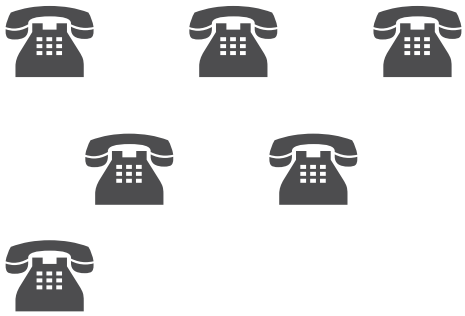

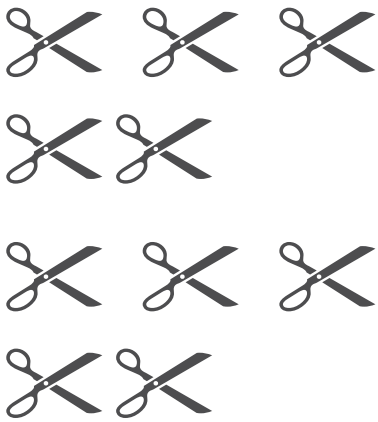

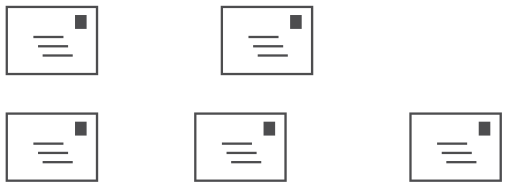

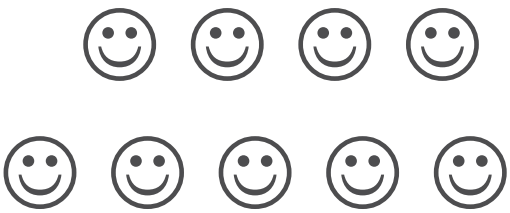

Count the object and write the total.

Match the group to the correct number.

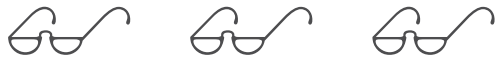	2
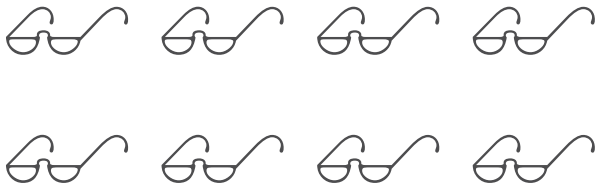	5
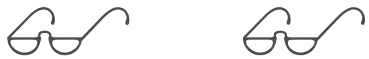	8
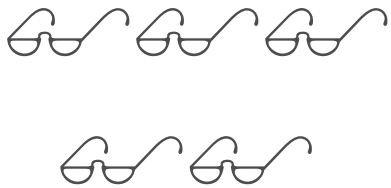	4
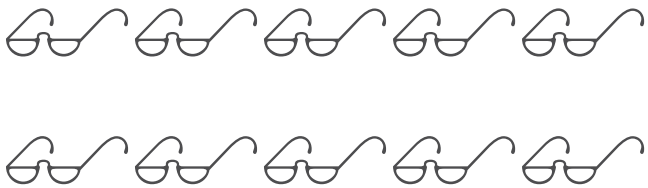	3
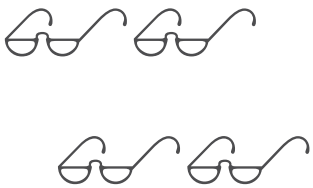	10